Die Zahl 0

Zeichne die verschiedenen Nullen nach.

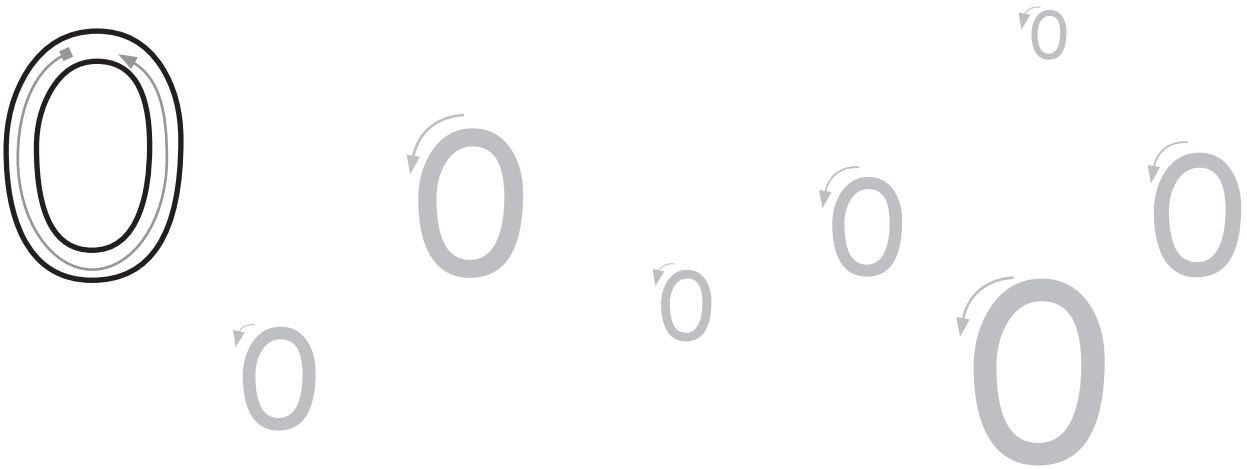

Schreibe die Anzahl der Früchte in die Kästchen.

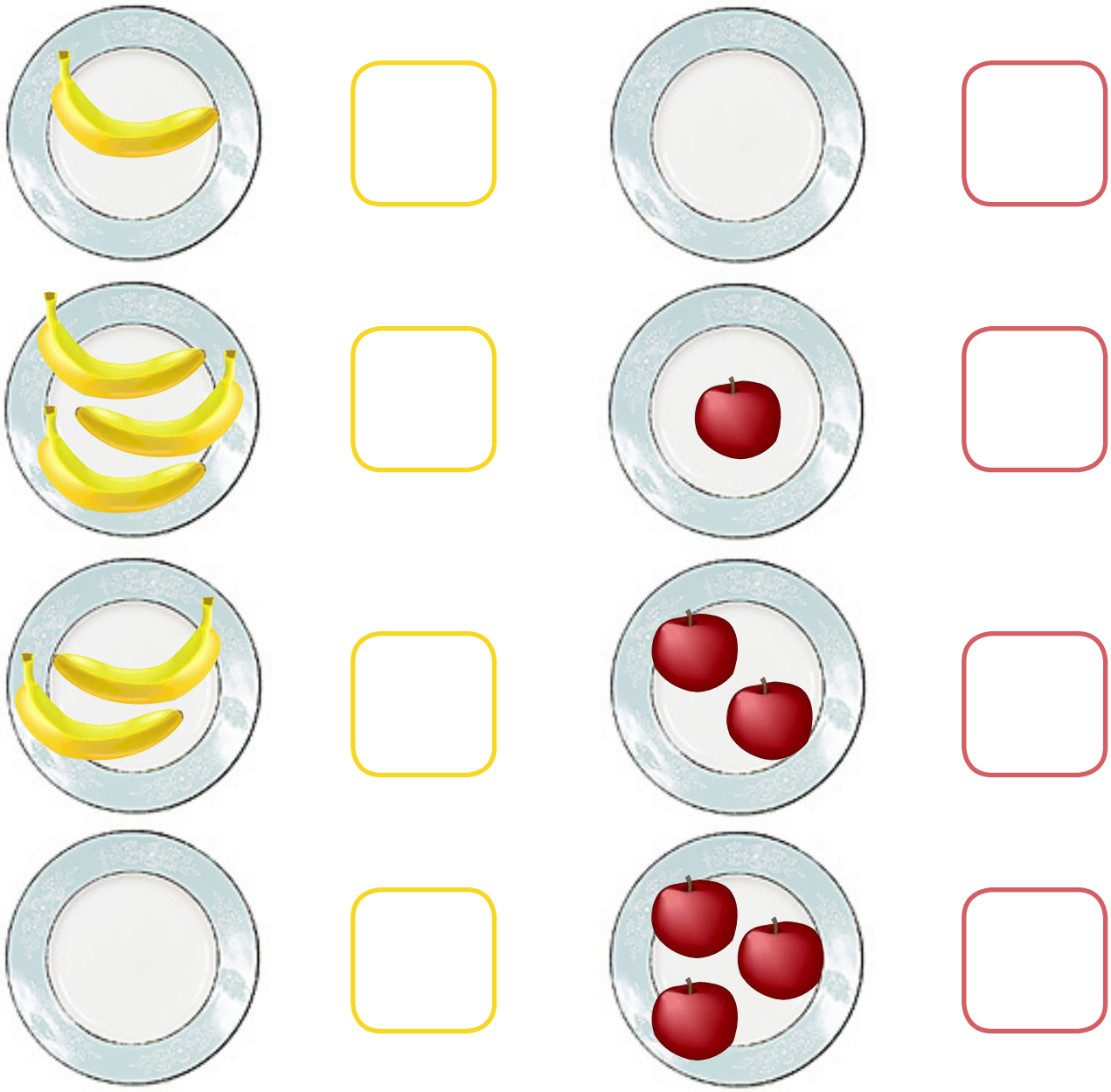

JI © Aduis